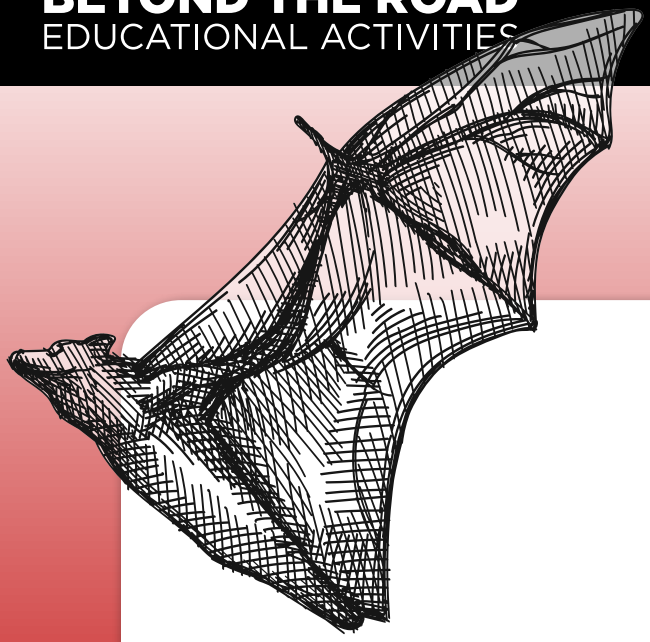

bats

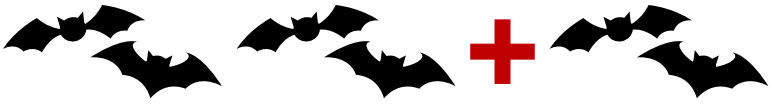

_____

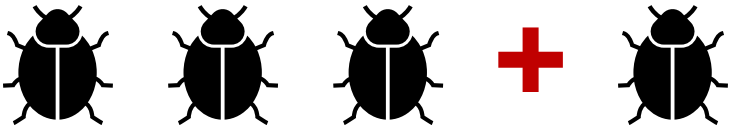

_____

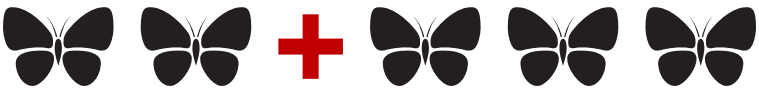

_____

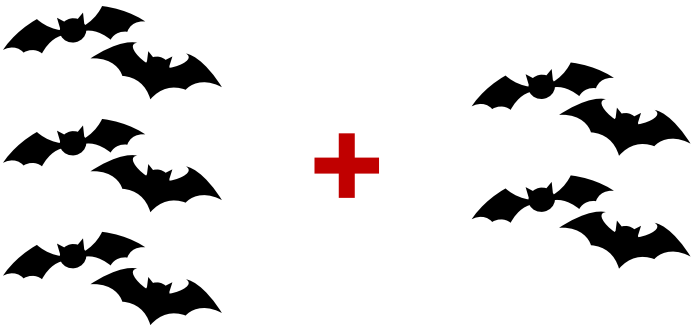

_____

Can you draw 5 bats plus 4 bugs?